Year 1: Week 4, Day 1

Add 10s to 2-digit numbers

Each day covers one maths topic. It should take you about 1 hour or just a little more.

1.

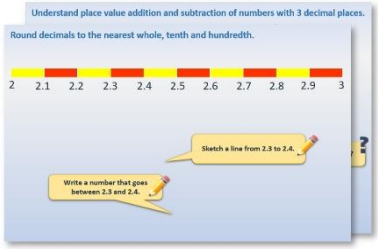

Start by reading through the **Learning Reminders**. They come from our *PowerPoint* slides.

2.

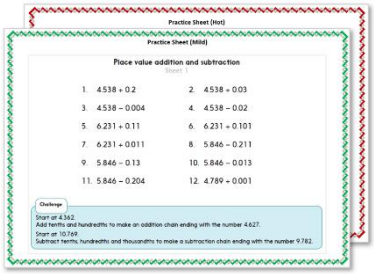

Tackle the questions on the **Practice Sheet**. There might be a choice of either Mild (easier) or Hot (harder)! Check the answers.

3.

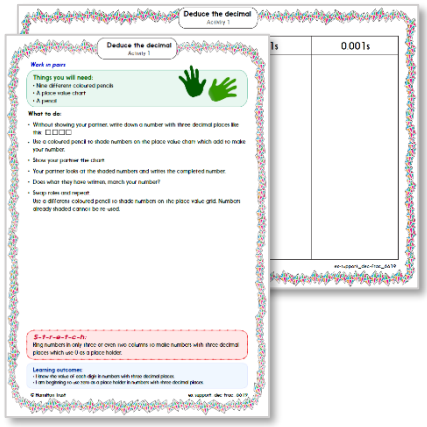

Finding it tricky? That's OK… have a go with a grown-up at **A Bit Stuck?**

4.

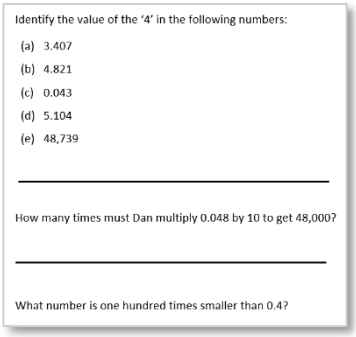

Have I mastered the topic? A few questions to **Check your understanding**. Fold the page to hide the answers!

Identify the value of the '4' in the following numbers:

(a) 3.407
(b) 4.821
(c) 0.043
(d) 5.104
(e) 48,739

How many times must Dan multiply 0.048 by 10 to get 48,000?

What number is one hundred times smaller than 0.4?

© Hamilton Trust

Learning Reminders

Adding 10s to a 2-digit number.

1-100 number grid

1	2	3	4	5	6	7	8	9	10
11	12	13	14	15	16	17	18	19	20
21	22	23	24	25	26	27	28	29	30
31	32	33	34	35	36	37	38	39	40
41	42	43	44	45	46	47	48	49	50
51	52	53	54	55	56	57	58	59	60
61	62	63	64	65	66	67	68	69	70
71	72	73	74	75	76	77	78	79	80
81	82	83	84	85	86	87	88	89	90
91	92	93	94	95	96	97	98	99	100

Can you remember how spider helps us to add?

Counting in 10s saves us having to count on in 1s, so makes counting a lot quicker!

What is 21 add 20?

$$21 + 20 = 41$$

© Hamilton Trust

Learning Reminders

Adding 10s to a 2-digit number.

1-100 number grid

1	2	3	4	5	6	7	8	9	10
11	12	13	14	15	16	17	18	19	20
21	22	23	24	25	26	27	28	29	30
31	32	33	34	35	36	37	38	39	40
41	42	43	44	45	46	47	48	49	50
51	52	53	54	55	56	57	58	59	60
61	62	63	64	65	66	67	68	69	70
71	72	73	74	75	76	77	78	79	80
81	82	83	84	85	86	87	88	89	90
91	92	93	94	95	96	97	98	99	100

Let's try 26 add 30.

Where do you think Spider will land?

$$26 + 30 = 56$$

© Hamilton Trust

Learning Reminders

Adding 10s to a 2-digit number.

1-100 number grid

1	2	3	4	5	6	7	8	9	10
11	12	13	14	15	16	17	18	19	20
21	22	23	24	25	26	27	28	29	30
31	32	33	34	35	36	37	38	39	40
41	42	43	44	45	46	47	48	49	50
51	52	53	54	55	56	57	58	59	60
61	62	63	64	65	66	67	68	69	70
71	72	73	74	75	76	77	78	79	80
81	82	83	84	85	86	87	88	89	90
91	92	93	94	95	96	97	98	99	100

Can we do 27 add 40?

Where do you think Spider will land?

$$27 + 40 = 67$$

© Hamilton Trust

Practice Sheet Mild
Adding tens

Part A

The toy shop needs to increase all of its prices by 10p.
Can you work out the new prices?

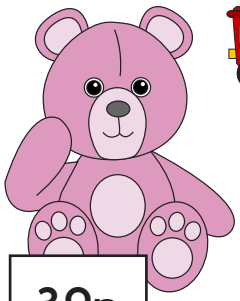
39p

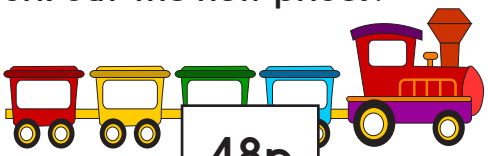
48p

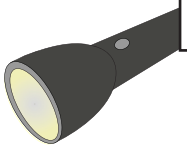
51p

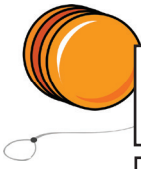
11p

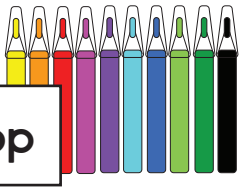
26p

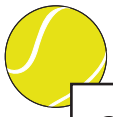
33p

Part B

The toy shop needs to increase all of its prices by 20p.
Can you work out the new prices?

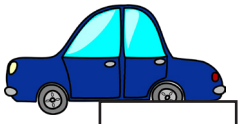
32p

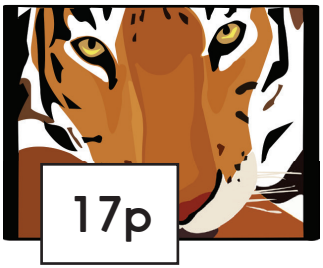
17p

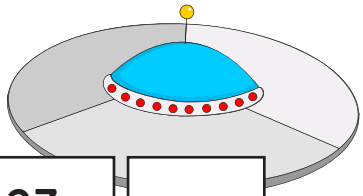
27p

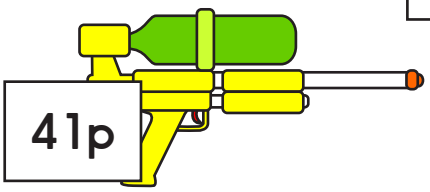
41p

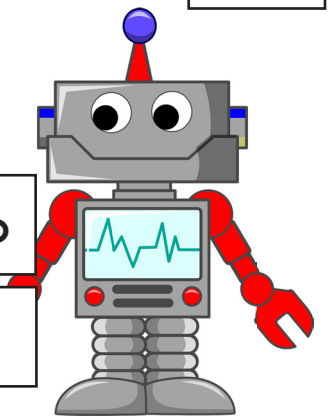
43p

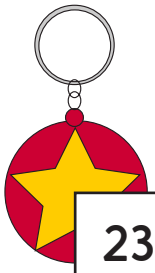
23p

© Hamilton Trust

Practice Sheet Hot
Adding tens

Part A

The toy shop needs to increase all of its prices by 40p.
Can you work out the new prices?

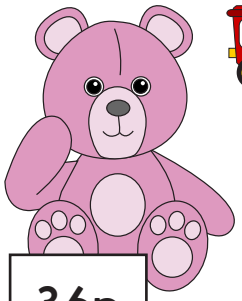
36p

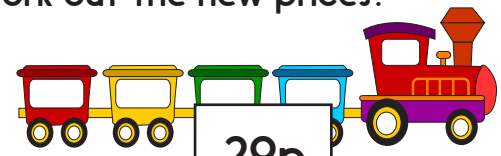
29p

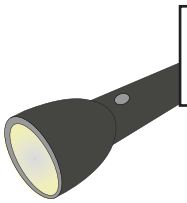
39p

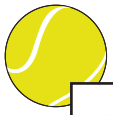
11p

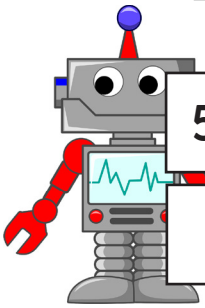
58p

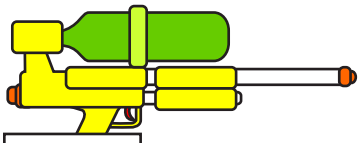
47p

Part B

These toys have had a price increase too but the owner cannot work out how much.

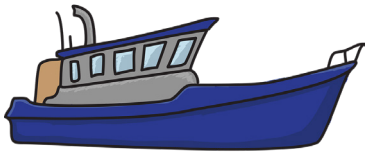

Boat

~~33p~~ 53p

How much has the price increased?

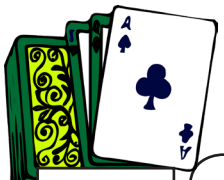
~~46p~~ 86p

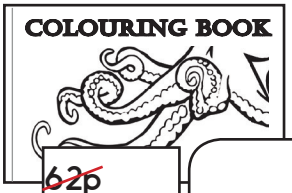

~~62p~~ 92p

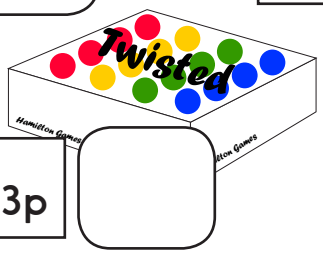

~~13p~~ 53p

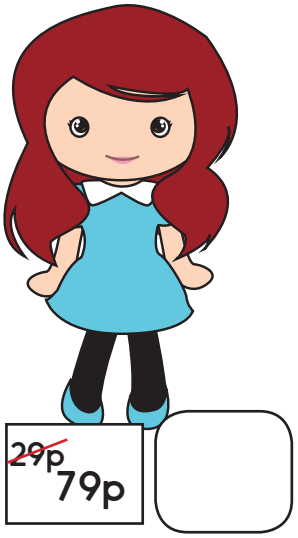
~~29p~~ 79p

© Hamilton Trust

Practice Sheets
1-100 grid

1	2	3	4	5	6	7	8	9	10
11	12	13	14	15	16	17	18	19	20
21	22	23	24	25	26	27	28	29	30
31	32	33	34	35	36	37	38	39	40
41	42	43	44	45	46	47	48	49	50
51	52	53	54	55	56	57	58	59	60
61	62	63	64	65	66	67	68	69	70
71	72	73	74	75	76	77	78	79	80
81	82	83	84	85	86	87	88	89	90
91	92	93	94	95	96	97	98	99	100

© Hamilton Trust

Practice Sheets Answers

Adding tens (mild)

Part A

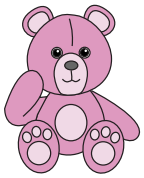

39p + 10p = 49p

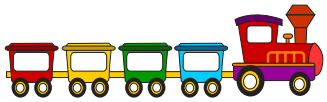

48p + 10p = 58p

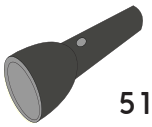

51p + 10p = 61p

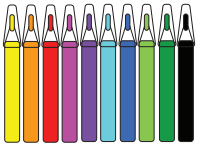

26p + 10p = 36p

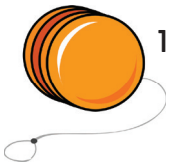

11p + 10p = 21p

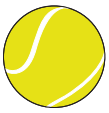

33p + 10p = 43p

Part B

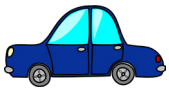

32p + 20p = 52p

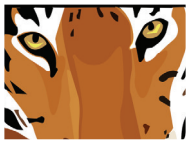

17p + 20p = 37p

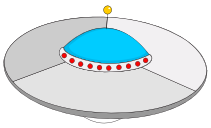

27p + 20p = 47p

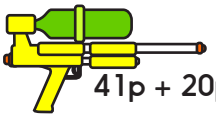

41p + 20p = 61p

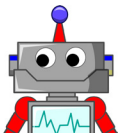

43p + 20p = 63p

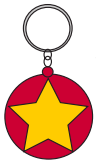

23p + 20p = 43p

Adding tens (hot)

Part A

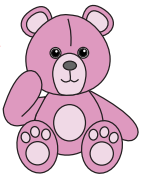

36p + 40p = 76p

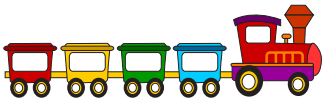

29p + 40p = 69p

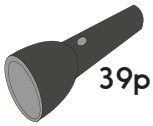

39p + 40p = 79p

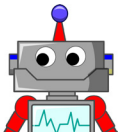

58p + 40p = 98p

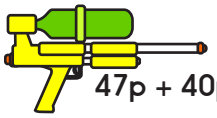

47p + 40p = 87p

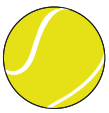

11p + 40p = 51p

Part B

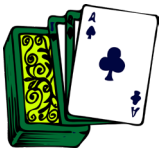

46p + 40p = 86p

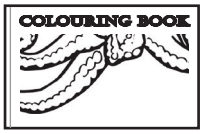

62p + 30p = 92p

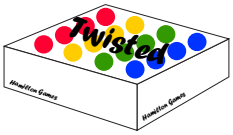

13p + 40p = 53p

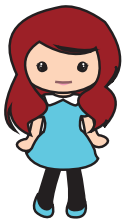

29p + 50p = 79p

© Hamilton Trust

A Bit Stuck?
Spider adds

Work in pairs

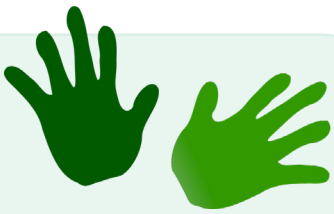

Things you will need:
- A 1-100 grid
- A spider
- Spider sums
- A pencil

What to do:

- Choose a Spider sum.
- Place Spider on the first number in the sum.
- Use Spider to add 10. Write the answer in the sum.
- Repeat for as many sums as you can.

S-t-r-e-t-c-h:
Make up some of your own Spider sums.

Learning outcomes:
- I can use Spider to add 10 to 2-digit numbers.

© Hamilton Trust

A Bit Stuck?
Spider adds

18 + 10 =	
24 + 10 =	
27 + 10 =	
38 + 10 =	
36 + 10 =	
50 + 10 =	
42 + 10 =	
85 + 10 =	

© Hamilton Trust

A Bit Stuck?
Spider adds

1	2	3	4	5	6	7	8	9	10
11	12	13	14	15	16	17	18	19	20
21	22	23	24	25	26	27	28	29	30
31	32	33	34	35	36	37	38	39	40
41	42	43	44	45	46	47	48	49	50
51	52	53	54	55	56	57	58	59	60
61	62	63	64	65	66	67	68	69	70
71	72	73	74	75	76	77	78	79	80
81	82	83	84	85	86	87	88	89	90
91	92	93	94	95	96	97	98	99	100

© Hamilton Trust

A Bit Stuck?
Spider adds

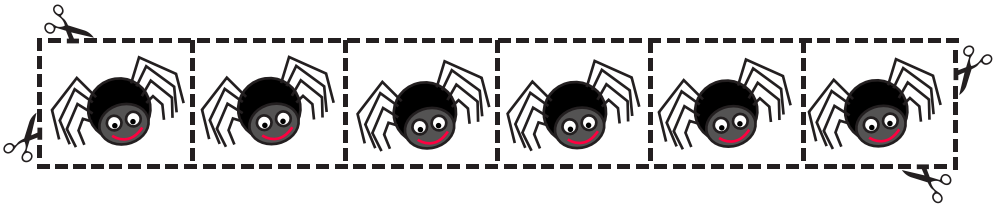

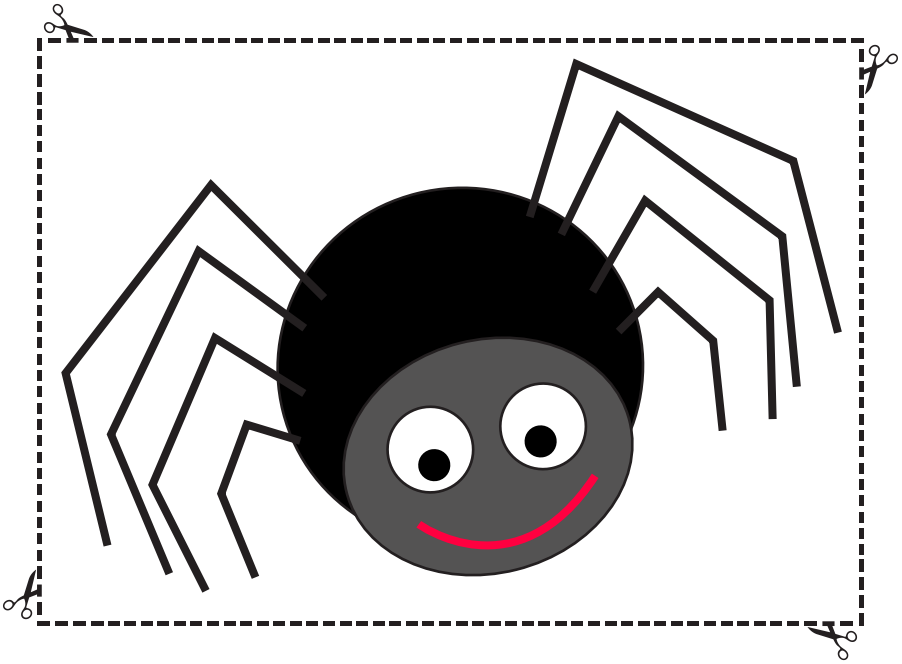

© Hamilton Trust

A Bit Stuck?
Spider adds

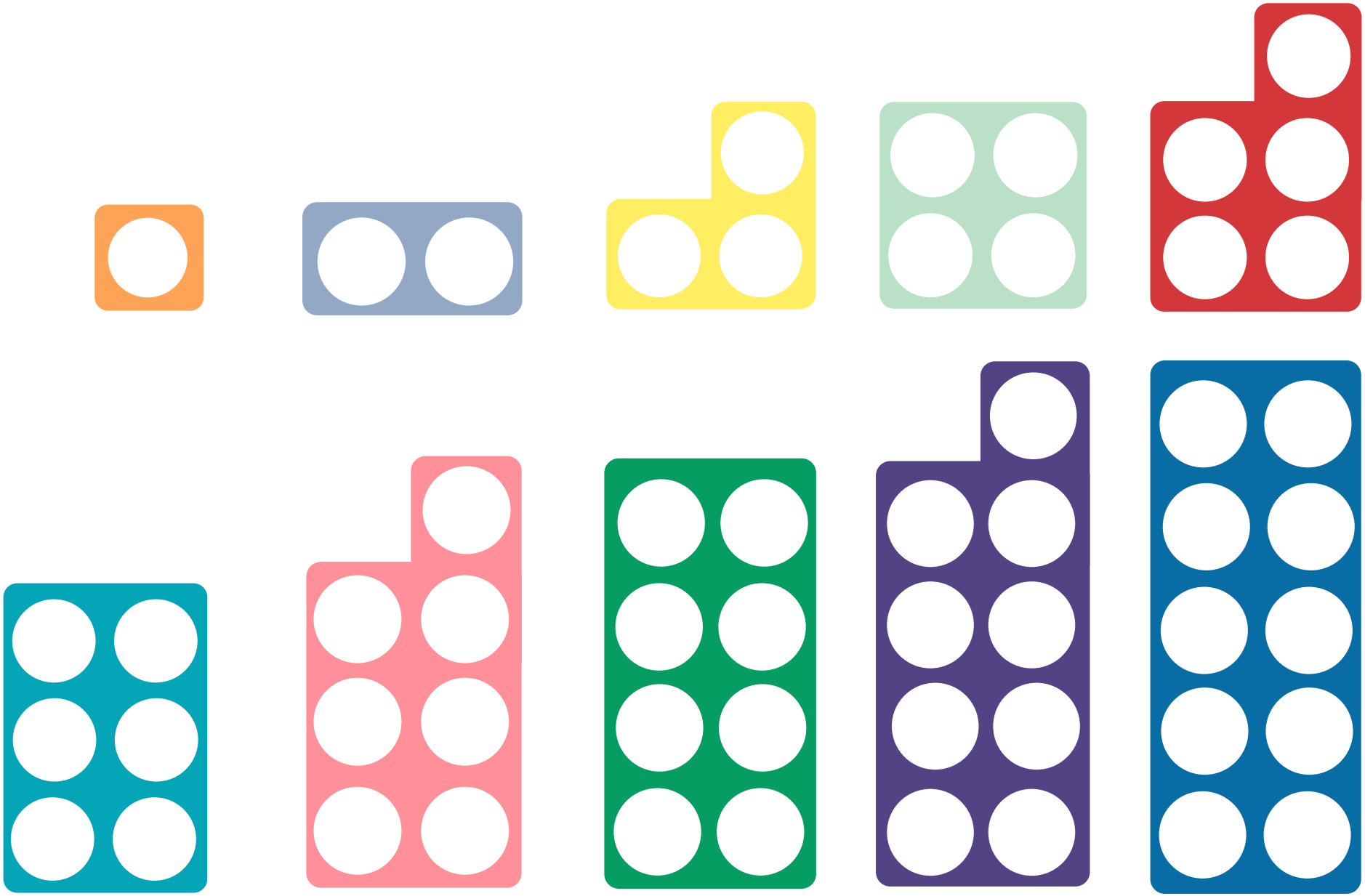

© Hamilton Trust

Check your understanding

Questions

Complete each sentence.

54 + 10 = ☐

37 + ☐ = 47

42 + 20 = ☐

☐ + 20 = 83

66 + ☐ = 96

Add 30 to each number:

53 24 18 46

Fold here to hide answers

Check your understanding

Answers

Complete each sentence.

54 + 10 = 64 37 + 10 = 47

42 + 20 = 62 63 + 20 = 83

66 + 30 = 96

Some children may find the questions with the missing number on the left hand side (what has to be added to 37 to equal 47) trickier.

Add 30 to each number:

53 83 24 54 18 48 46 76

© Hamilton Trust