Week 7, Day 1
Adding money

Each day covers one maths topic. It should take you about 1 hour or just a little more.

1.

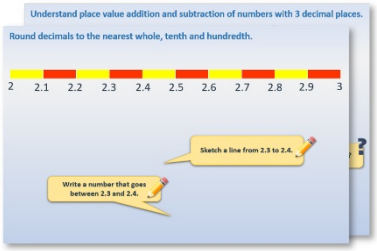

Start by reading through the **Learning Reminders**. They come from our *PowerPoint* slides.

2.

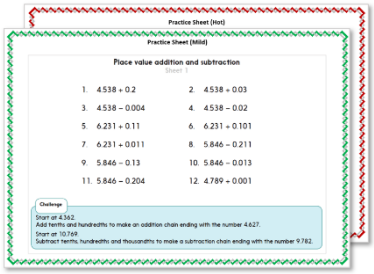

Tackle the questions on the **Practice Sheet**. There might be a choice of either Mild (easier) or Hot (harder)! Check the answers.

3.

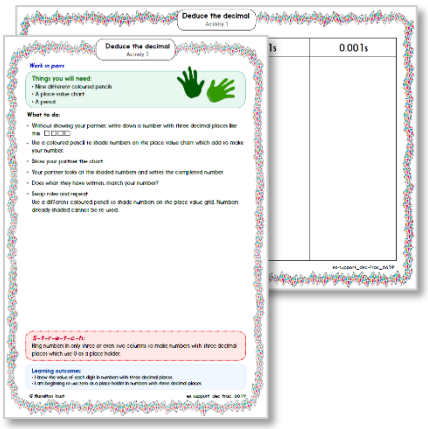

Finding it tricky? That's OK… have a go with a grown-up at **A Bit Stuck?**

4.

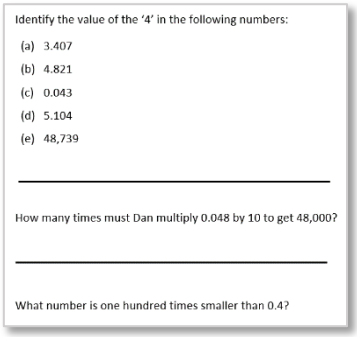

Have I mastered the topic? A few questions to **Check your understanding**. Fold the page to hide the answers!

Identify the value of the '4' in the following numbers:

(a) 3.407
(b) 4.821
(c) 0.043
(d) 5.104
(e) 48,739

How many times must Dan multiply 0.048 by 10 to get 48,000?

What number is one hundred times smaller than 0.4?

© Hamilton Trust

Learning Reminders

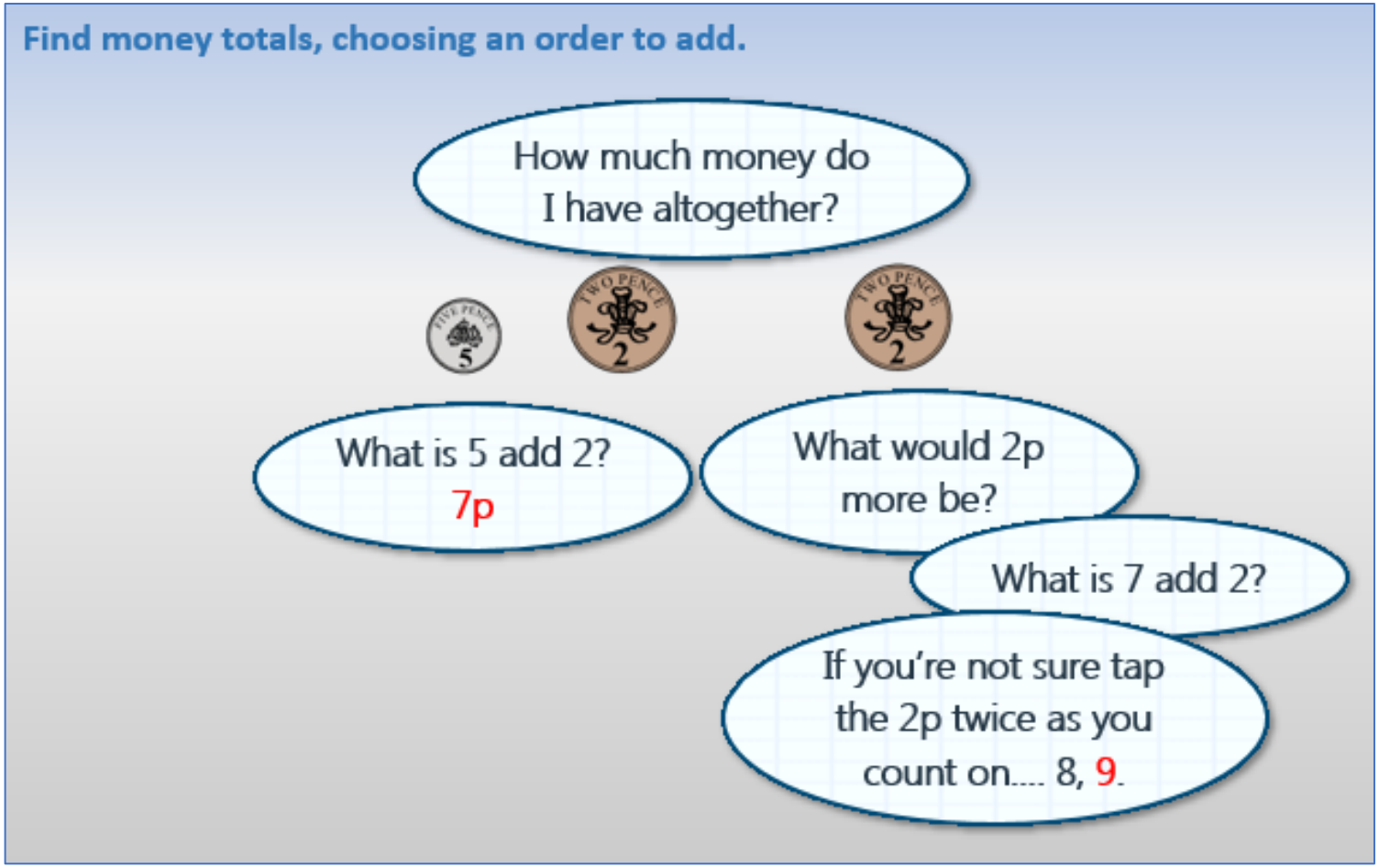

© Hamilton Trust

Learning Reminders

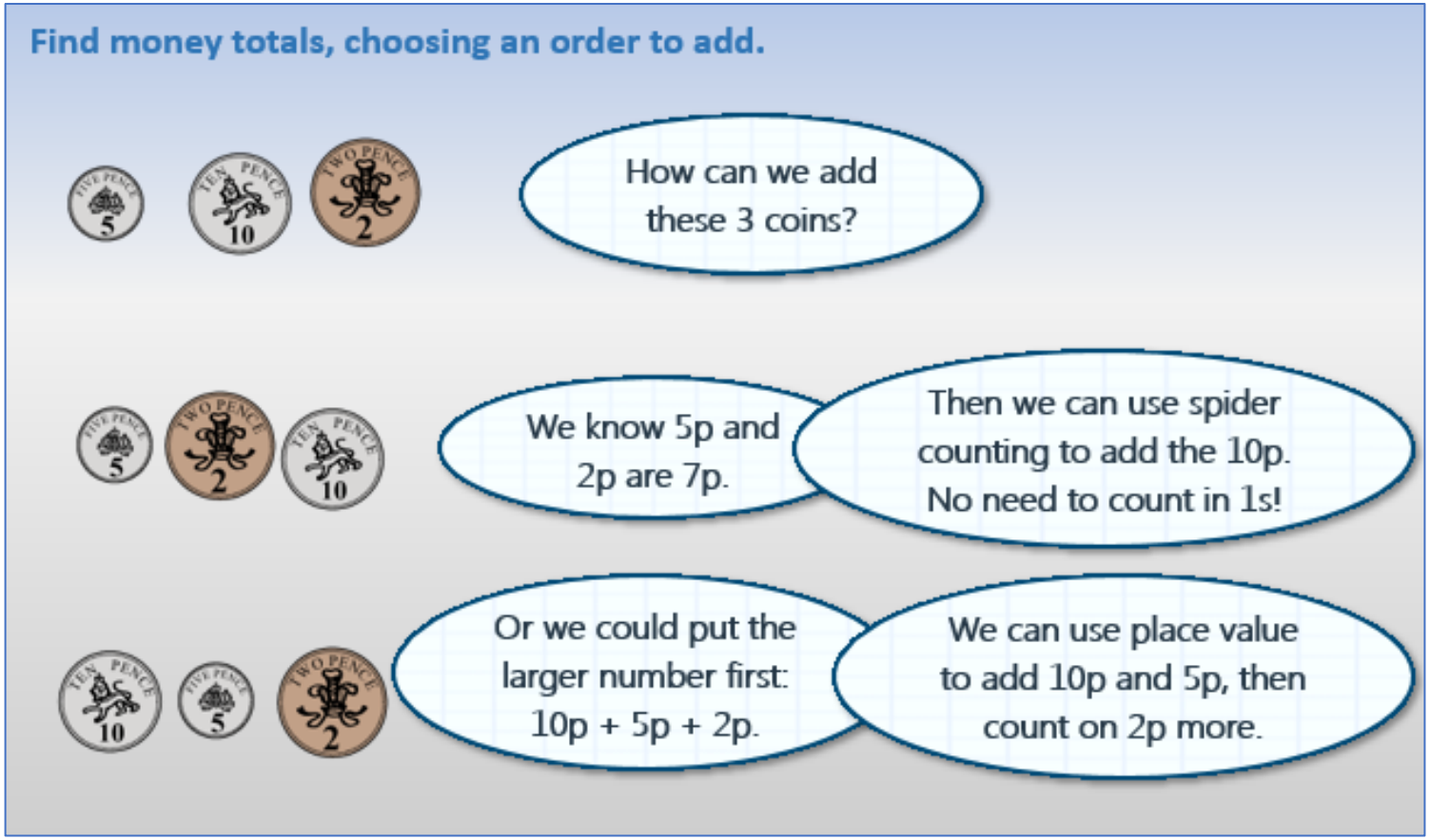

© Hamilton Trust

Learning Reminders

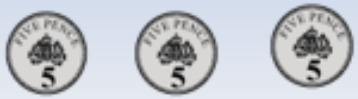

Find money totals, choosing an order to add.

How much money do I have altogether this time?

What is 5 add 5?

And 10 add 5?

Use the facts you know... no need to count in 1s all the time!

© Hamilton Trust

Practice Sheet Mild

Find the money totals

1. 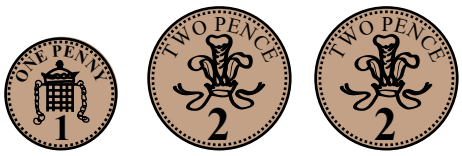

2. 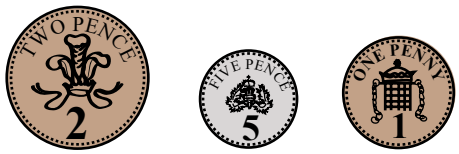

3. 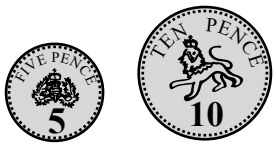

4. 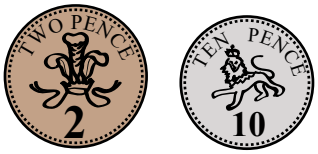

5. 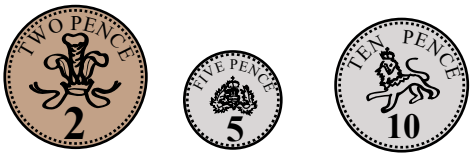

6. 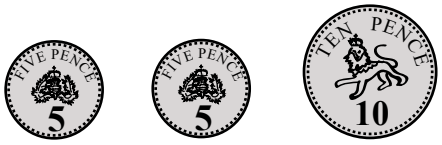

7. 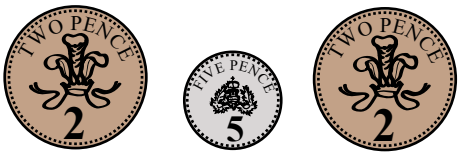

8. 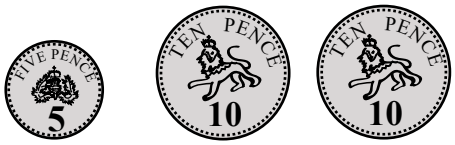

© Hamilton Trust

Practice Sheet Hot

Find the money totals

1. 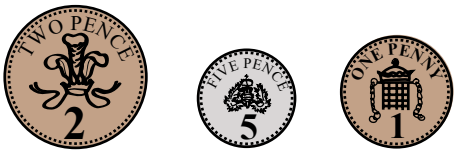

2. 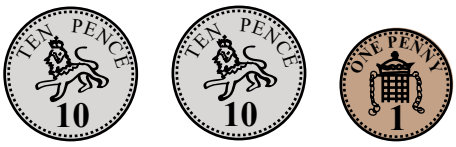

3. 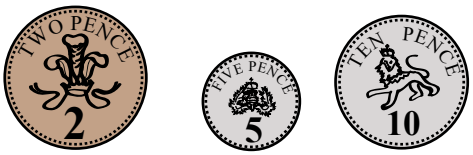

4. 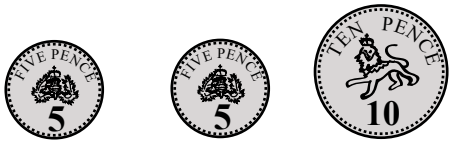

5. 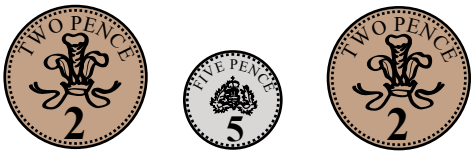

6. 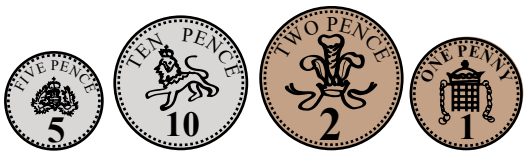

7. 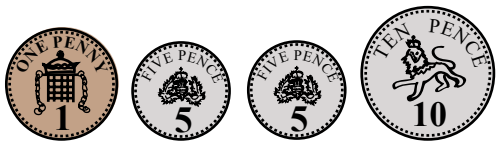

8. 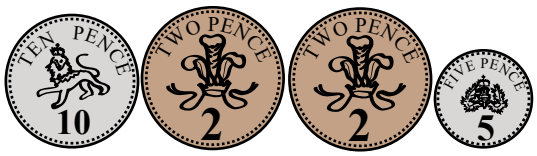

© Hamilton Trust

Practice Sheets Answers

Find the money totals (mild)

1. 2p + 2p + 1p = 5p
2. 5p + 2p + 1p = 8p
3. 10p + 5p = 15p
4. 10p + 2p = 12p
5. 10p + 5p + 2p = 17p
6. 10p + 5p + 5p = 20p
7. 5p + 2p + 2p = 9p
8. 10p + 10p + 5p = 25p

Find the money totals (hot)

1. 5p + 2p + 1p = 8p
2. 10p + 10p + 1p = 21p
3. 10p + 5p + 2p =17p
4. 10p + 5p + 5p = 20p
5. 5p + 2p + 2p = 9p
6. 10p + 5p + 2p + 1p = 18p
7. 10p + 5p + 5p + 1p = 21p
8. 10p + 5p + 2p + 2p = 19p

© Hamilton Trust

A Bit Stuck?
Coin totals

You will need:

- Three each of 1p, 2p, 5p, 10p and 20p coins

What to do:

- Place a pile of 1p, 2p, 5p, 10p and 20p coins in the middle of the table.
- Choose two coins.
- Decide what order to add them. Place the coins in that order.

For example:

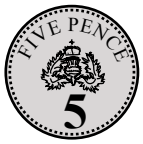

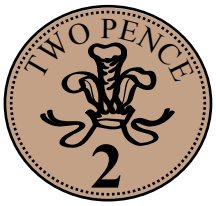

You choose the 2p and 5p coins.
Put the 5p coin first.
Add the 2p.
If you don't know 5 + 2, then count on from 5, tapping the 2p coin twice and saying, 'six, seven'.

- Write the addition number sentence, e.g. 5p + 2p = 7p.
- Put the coins back and repeat.
- Write at least five different additions.

S-t-r-e-t-c-h:

Choose three coins.
Think about how to add them and put them in that order.
Find the total and write the sum.

© Hamilton Trust

Check your understanding

Questions

I have three coins with a total of 9p. What coins have I got?
You can use coins to help you.

I have three coins with a total of 16p. What coins have I got?
You can use coins to help you.

I have three different coins. Each coin is worth less than 20p.
Write some different amounts I might have.
Can you find all four?

Fold here to hide answers

Check your understanding

Answers

I have three coins with a total of 9p. What coins have I got?
You can use coins to help you.
5p, 2p and 2p

I have three coins with a total of 16p. What coins have I got?
You can use coins to help you.
10p, 5p and 1p

I have three different coins. Each coin is worth less than 20p.
Write some different amounts I might have.
Can you find all four?
17p = 10p, 5p and 2p.
16p = 10p, 5p and 1p.
13p = 10p, 2p and 1p.
8p = 5p, 2p and 1p.

© Hamilton Trust