Finding the Fraction of a Group of Objects

twinkl www.twinkl.co.uk
Copyright © 2010 twinkl Ltd

WALT: find and write a fraction of a group of objects

WILF: I know what the **denominator** shows in a fraction. I know what the **numerator** shows in a fraction.

twinkl www.twinkl.co.uk
Copyright © 2010 twinkl Ltd

Are these 2 sentences true or false?

This number tells us how many parts we are looking at.

$$\frac{1}{10}$$

This number tells us how many equal parts there are that make 1 whole.

twinkl www.twinkl.co.uk
Copyright © 2010 twinkl Ltd

TRUE!

$$\frac{1}{10}$$

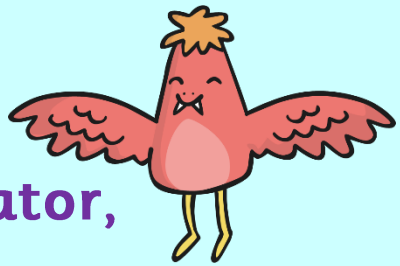

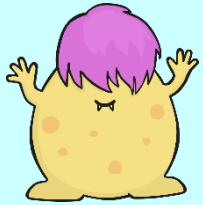

Nico the **numerator**,
He sits on **top**,
And tells us how many parts there are!

Lurking **below**,
The total she shows,
Is Domino **de-nomin-ator**!

twinkl www.twinkl.co.uk
Copyright © 2010 twinkl Ltd

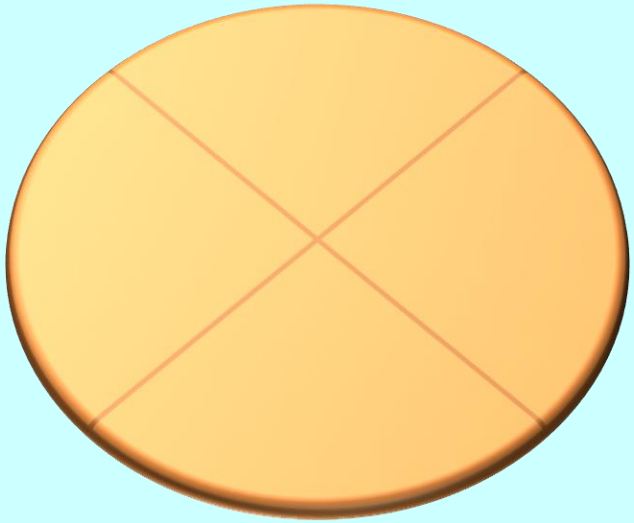

Fractions are fantastic when it comes to sharing with your friends because it helps you share equally.

To find any fraction you must first divide into equal parts.

www.twinkl.co.uk
Copyright © 2010 twinkl Ltd

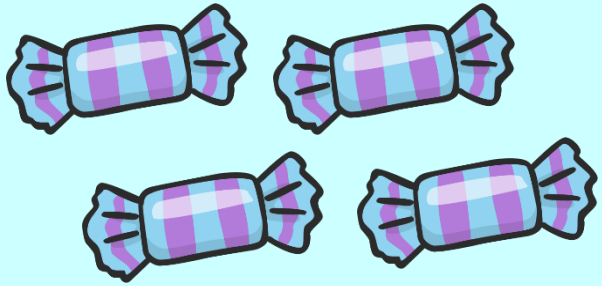

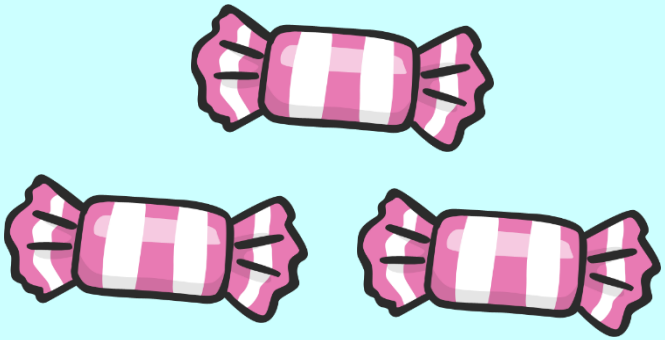

Here is a selection of sweets. Let's work out how many there are of each as a fraction.

First we'll find Domino the denominator.
How many sweets are there altogether?

twinkl www.twinkl.co.uk
Copyright © 2010 twinkl Ltd

There are 7 sweets altogether so we are using sevenths.
This means Domino the denominator is 7.

$$\frac{}{7}$$

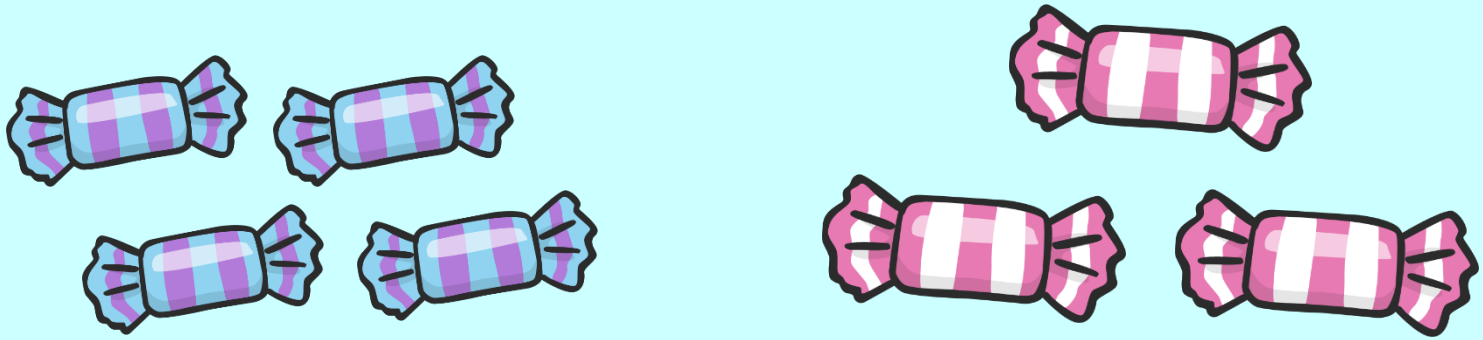

www.twinkl.co.uk
Copyright © 2010 twinkl Ltd

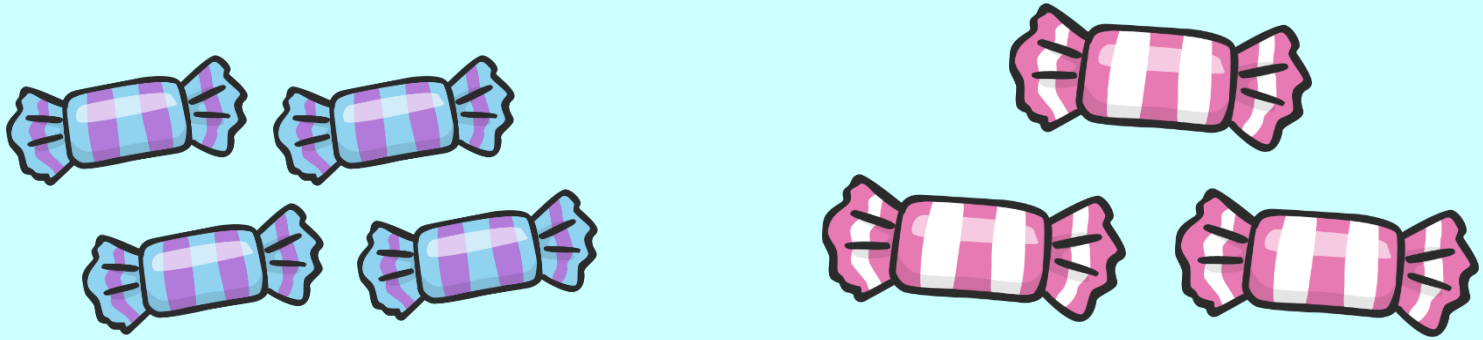

As a fraction how many of the sweets are blue?

$$\frac{}{7}$$

www.twinkl.co.uk
Copyright © 2010 twinkl Ltd

4 out of the 7 sweets are blue, so as a fraction, three sevenths of these sweets are pink.

As a fraction, how many of the sweets are blue?

$$\frac{4}{7}$$

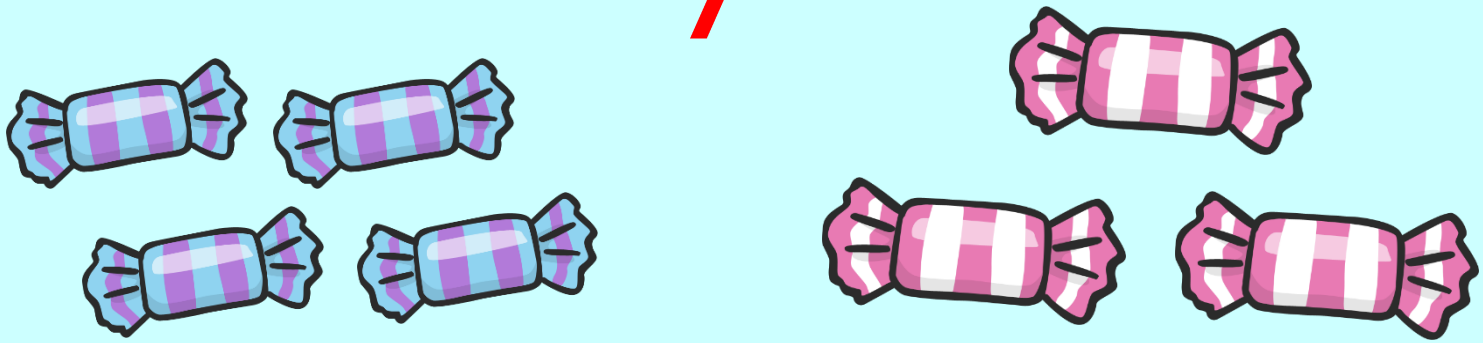

www.twinkl.co.uk
Copyright © 2010 twinkl Ltd

Three sevenths of these sweets are pink.

$$\frac{3}{7}$$

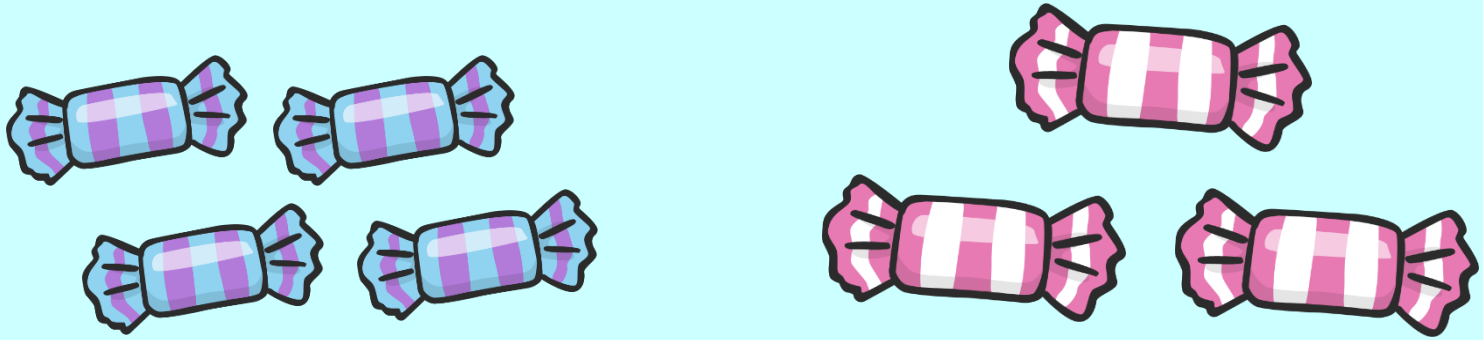

www.twinkl.co.uk
Copyright © 2010 twinkl Ltd

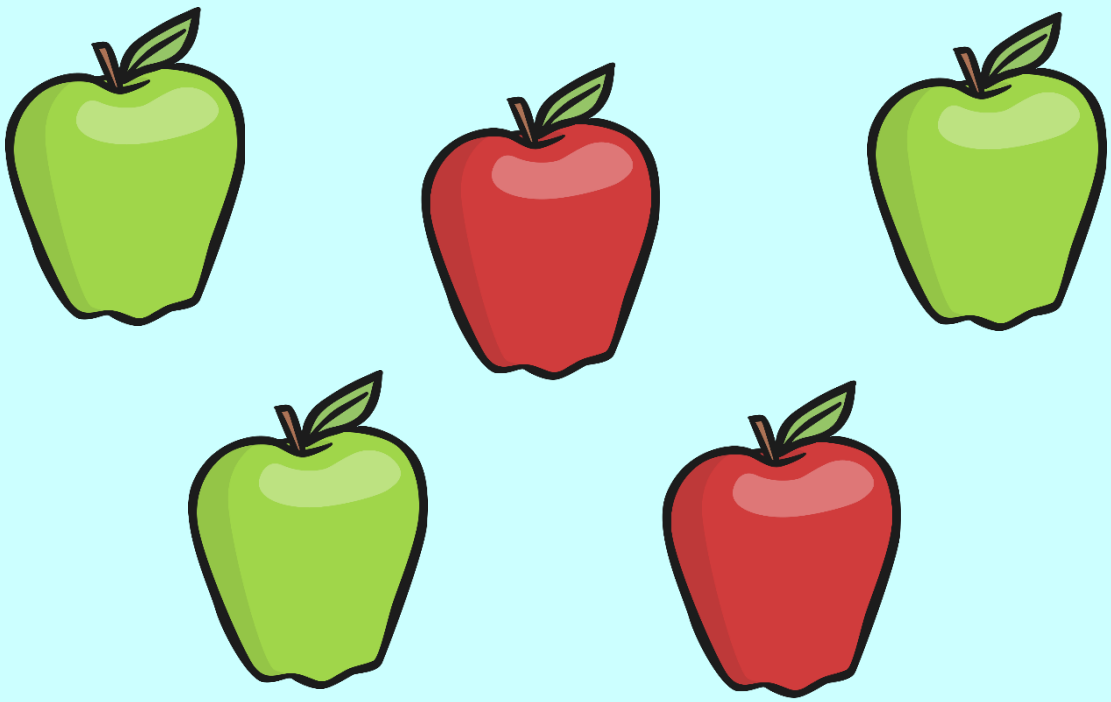

As a fraction, how many of these apples are red?

How many are green as a fraction?

twinkl www.twinkl.co.uk
Copyright © 2010 twinkl Ltd

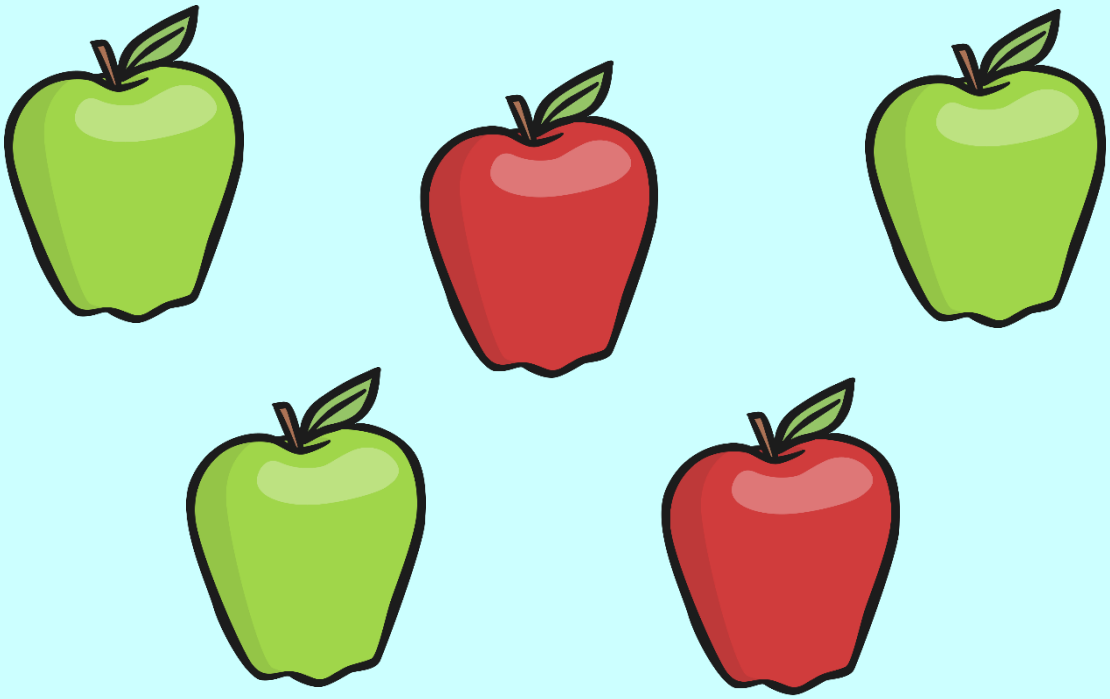

There are 5 apples so we are using fifths which makes Domino the denominator 5.

Three fifths of the apples are green. $\frac{3}{5}$

Two fifths of the apples are red. $\frac{2}{5}$

twinkl www.twinkl.co.uk
Copyright © 2010 twinkl Ltd

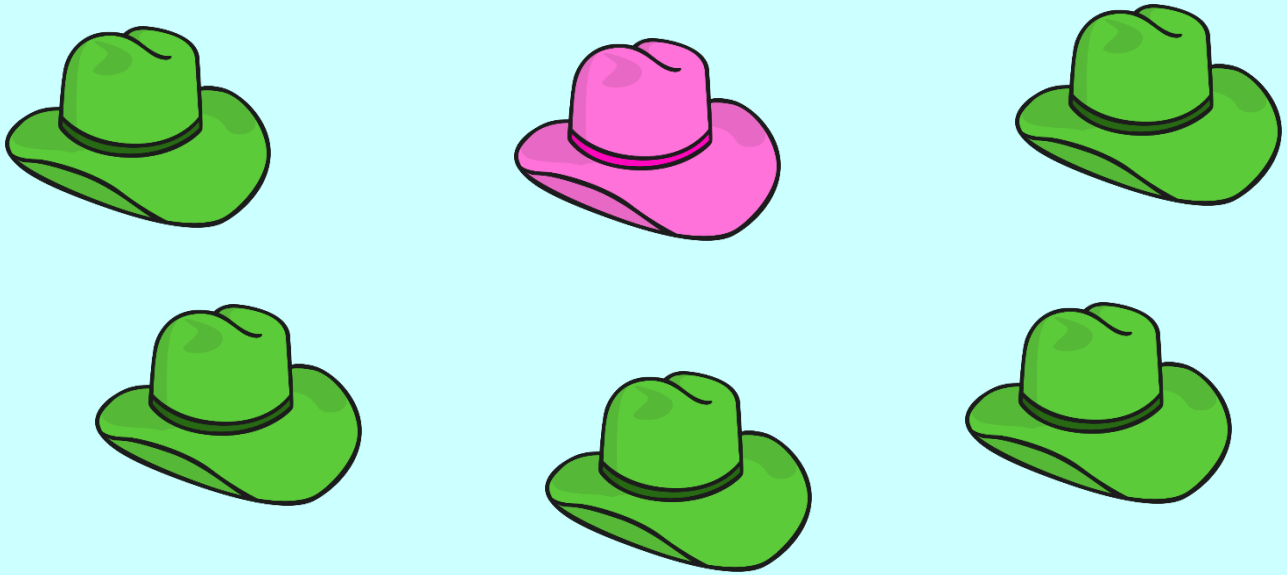

We want to know how many hats here are green as a fraction.

Which number is Nico the numerator and which number is Domino the denominator?

www.twinkl.co.uk
Copyright © 2010 twinkl Ltd

Nico the numerator is 5
and Domino the denominator is 6

$$\frac{5}{6}$$

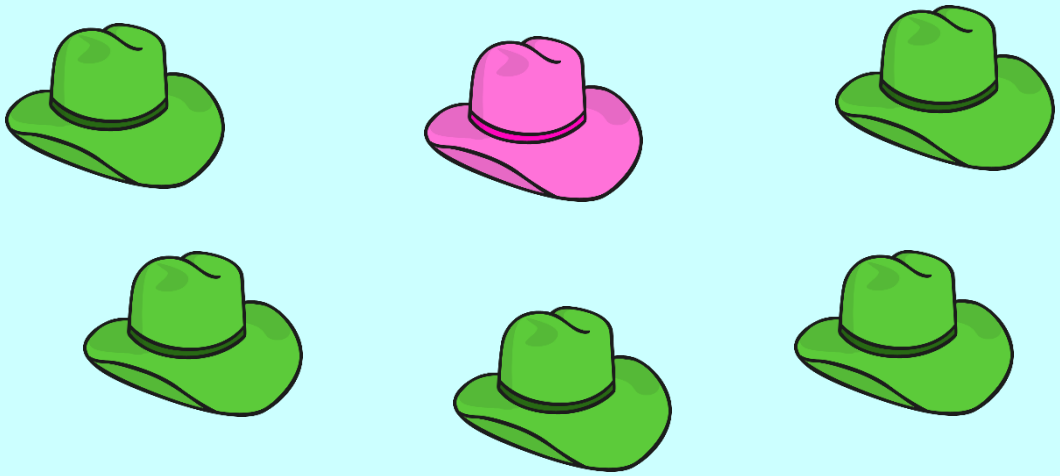

Five sixths of the hats are green, which means…

twinkl www.twinkl.co.uk
Copyright © 2010 twinkl Ltd

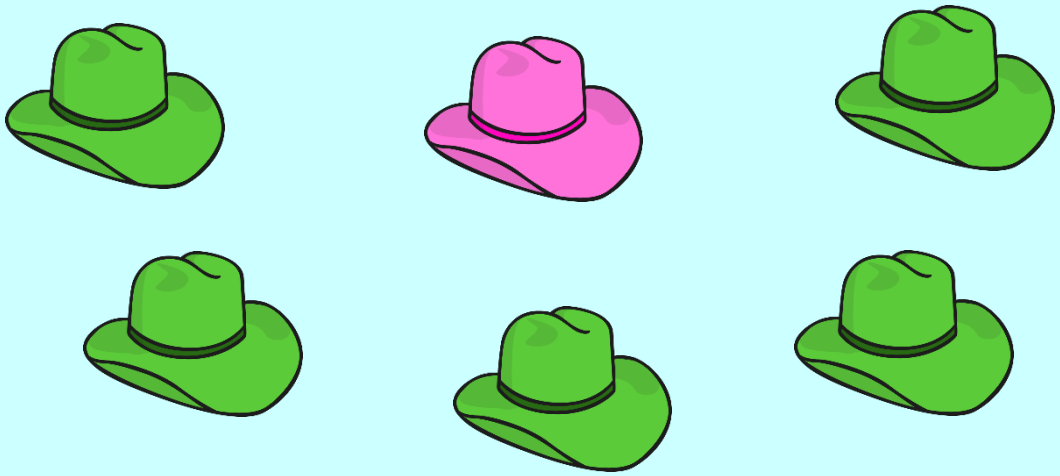

… one sixth of the hats are pink!

$$\frac{1}{6}$$

www.twinkl.co.uk
Copyright © 2010 twinkl Ltd

Plenary

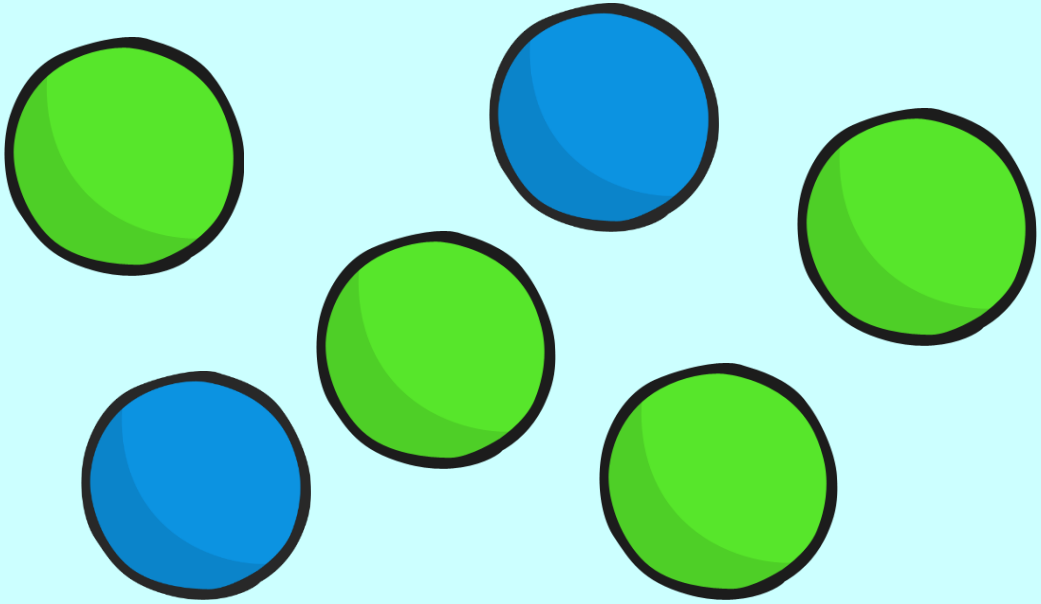

As a fraction, how many of these balls are green?

www.twinkl.co.uk
Copyright © 2010 twinkl Ltd

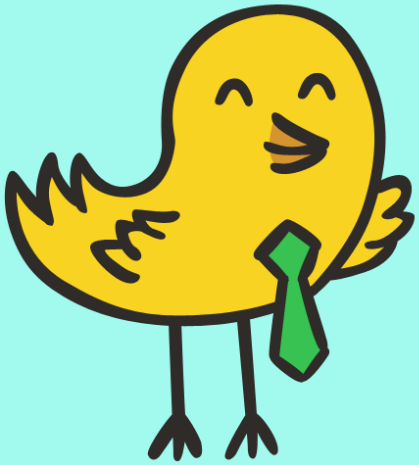

THE END

twinkl www.twinkl.co.uk
Copyright © 2010 twinkl Ltd