Thurs 19 Nov

BARVEMBER 2020

White Rose Maths

1

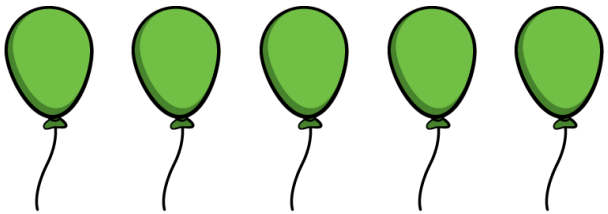

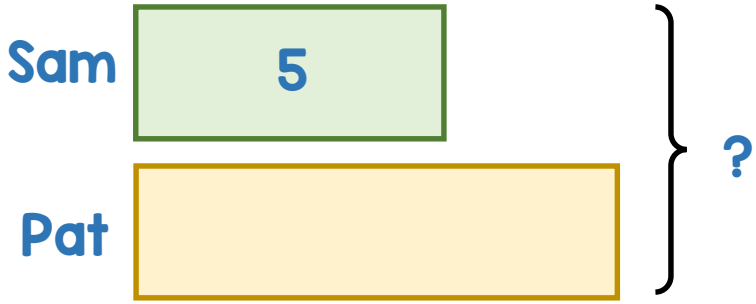

Sam has 5 balloons.

Pat has 3 more than Sam.

How many balloons do they have in total?

2

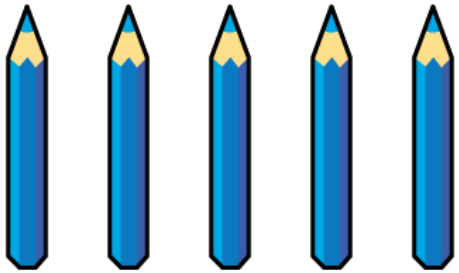

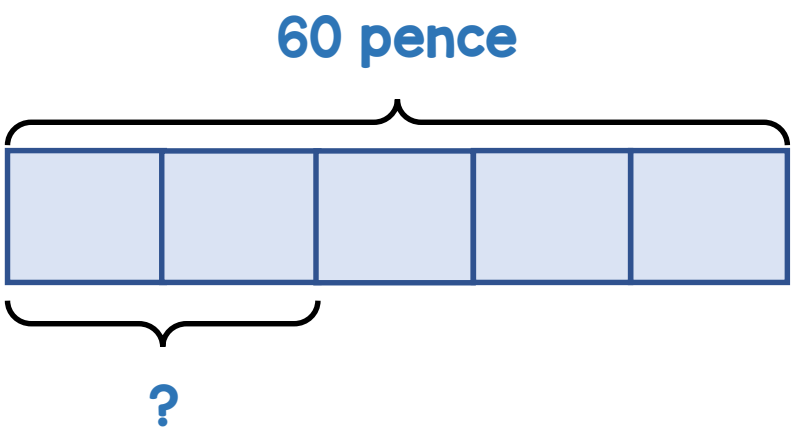

5 pencils cost 60 pence.

How much do 2 pencils cost?

Thurs 19 Nov

BARVEMBER 2020

White Rose Maths

3

Given that

$\frac{1}{2}$ of ★ = $\frac{1}{3}$ of ◆

and

★ + ◆ = 70

Find the value of each symbol.

★ ▭

◆ ▭

4

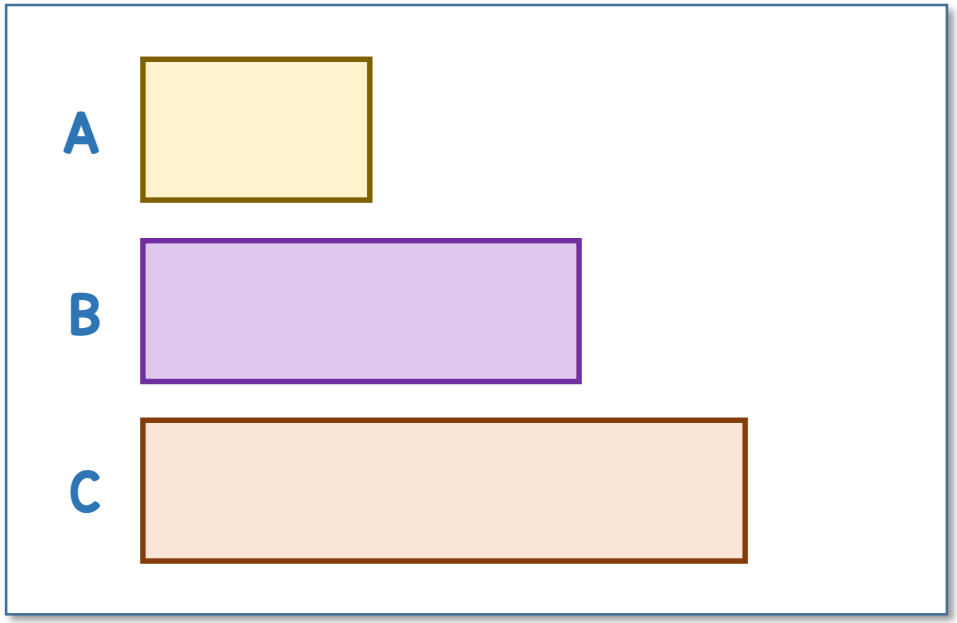

The three angles in a triangle are labelled A, B and C.

Angle B is twice the size of angle A.

Angle C is 40° greater than angle B.

What is the size of angle A?